Worksheet 7.1

Label the following intervals: P1, M2, M3, P4, P5, M6, M7 or P8.

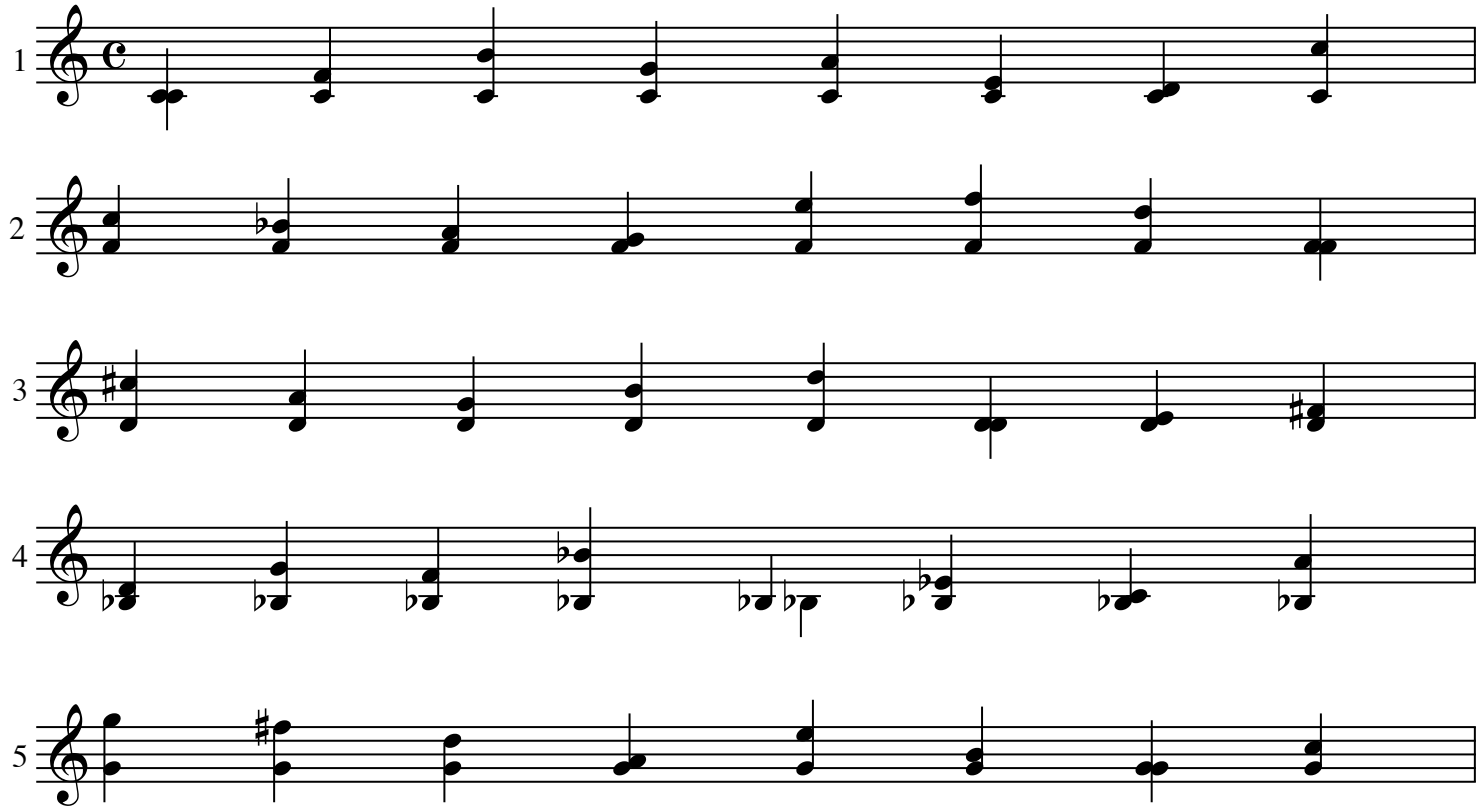

Draw in the note that correctly completes the given interval. The bottom note is given.

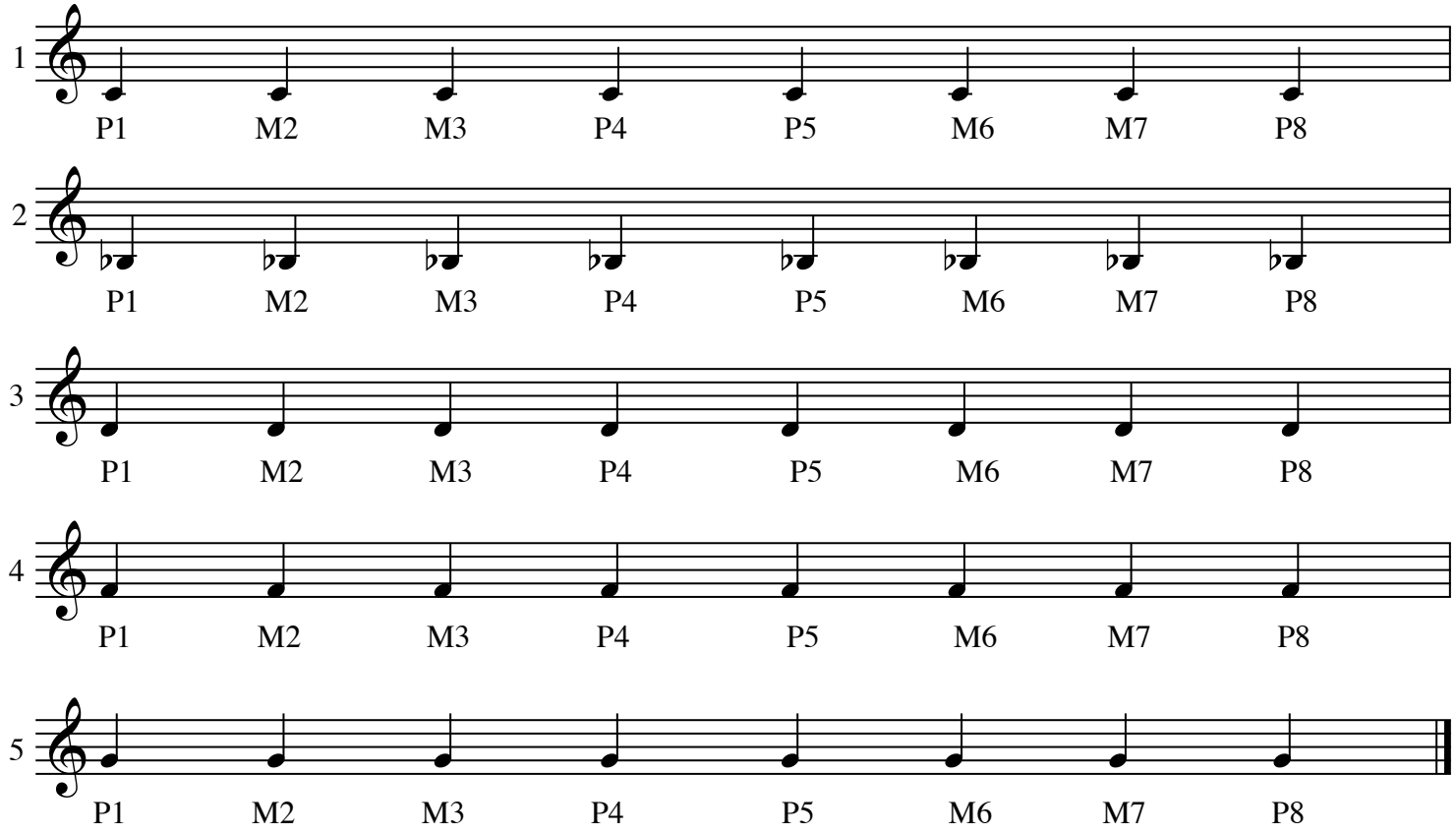

Elephantman Music Productions 2008